Recurso 14 :Observando con el microscopio

NOMBRE DE LA MUESTRA CELULA ANIMAL:

1.

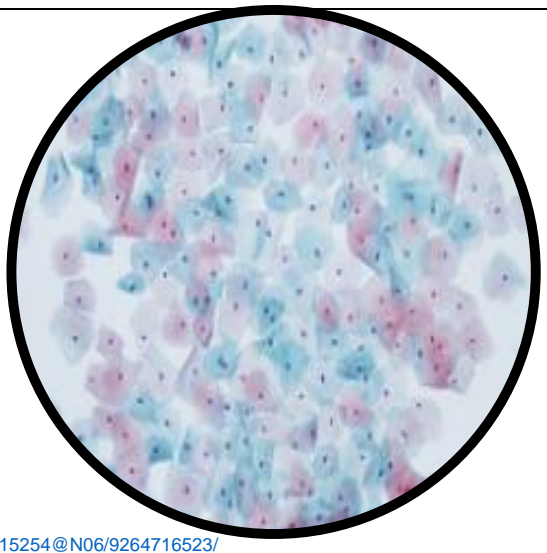

Trata de dibujar la muestra

Al menor aumento

Al mayor aumento

2. Explica brevemente la observación

https://www.flickr.com/photos/97815254@N06/9264716523/

OBSERVANDO CON EL MICROSCOPIO

NOMBRE DE LA MUESTRA CÉLULA VEGETAL:

1.

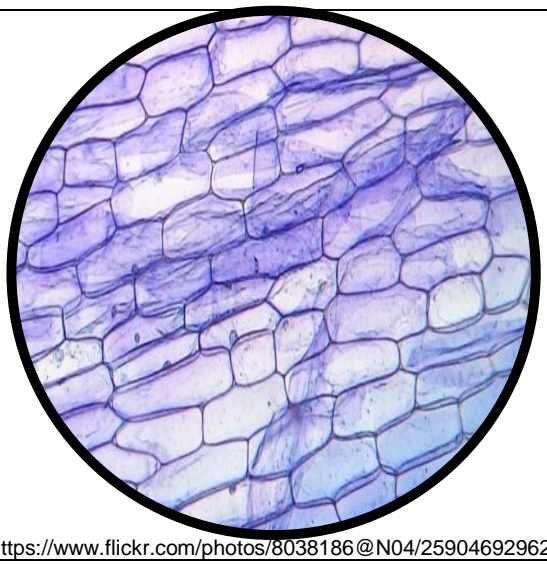

Trata de dibujar la muestra

Al menor aumento

Al mayor aumento

2. Explica brevemente la observación

https://www.flickr.com/photos/8038186@N04/25904692962/